Name: Class:

Time

Show the time for each clock.

1. 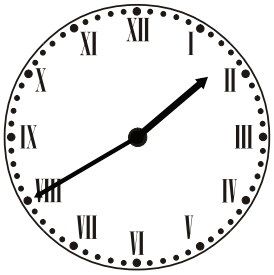

2. 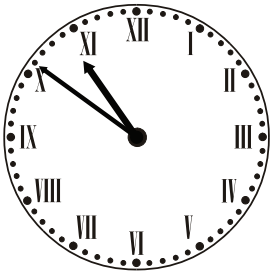

3. 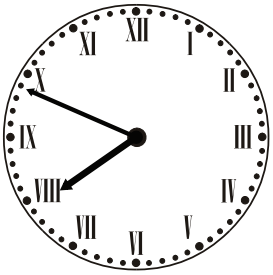

4. 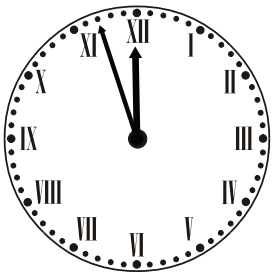

5. 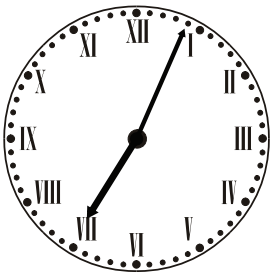

6. 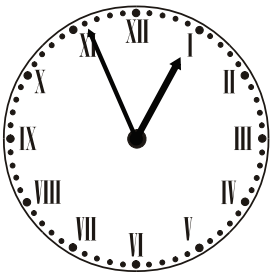

7. 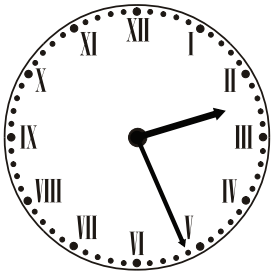

8. 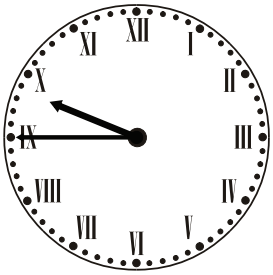

9. 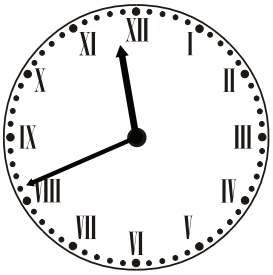

10. 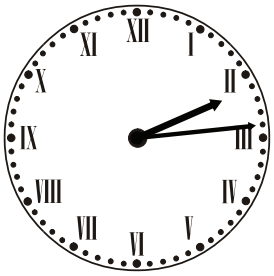

11. 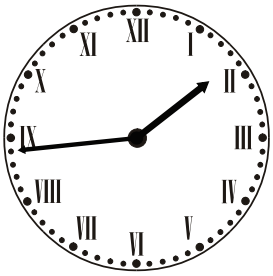

12. 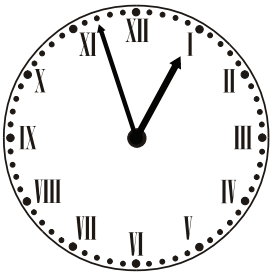

Name: Class:

Time

Show the time for each clock.

1.
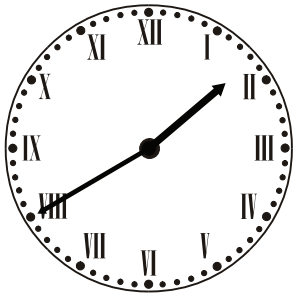
1:40

2.
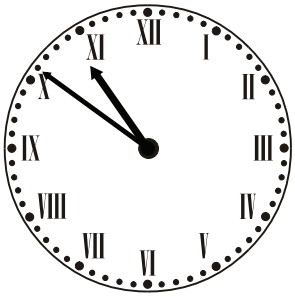
10:51

3.
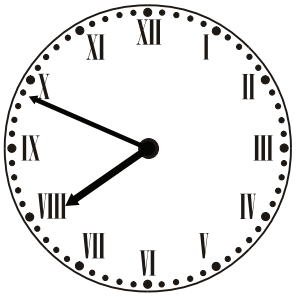
7:49

4.
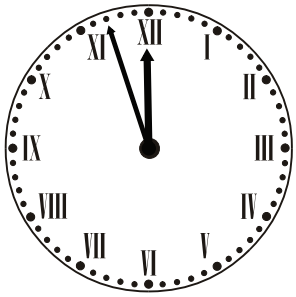
11:57

5.
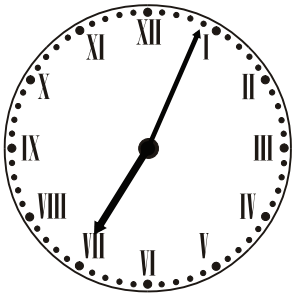
7:04

6.
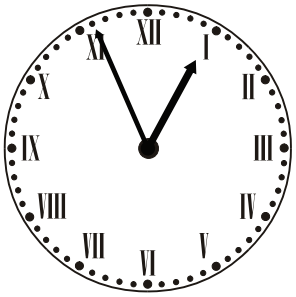
12:56

7.
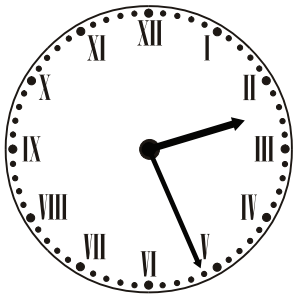
2:26

8.
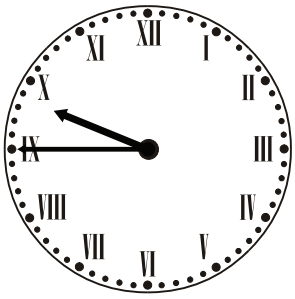
9:45

9.
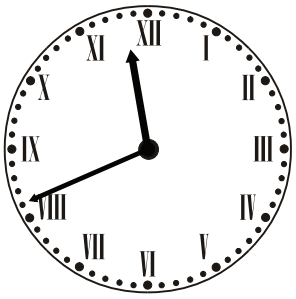
11:41

10.
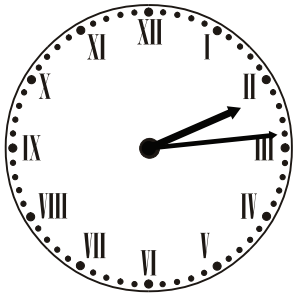
2:14

11.
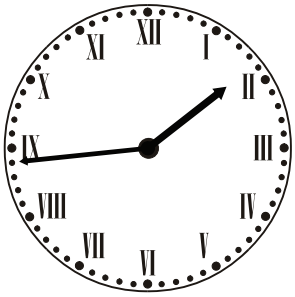
1:44

12.
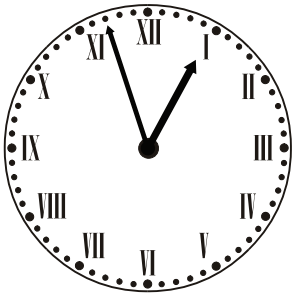
12:57