Subtraction

Name : ..... Class : .....

1 2 3 4 5 6 7 8 9 10

How many balls are left?

		Answer
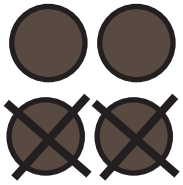	2-2=	
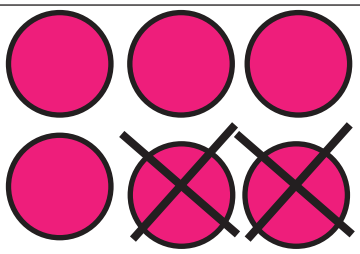	3-2=	
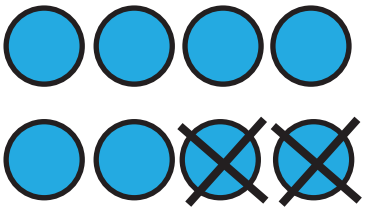	4-2=	
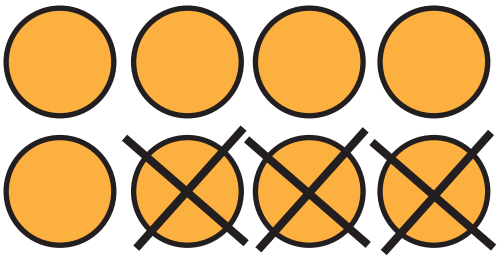	4-3=	