Comparing Objects

Name : ..... Class : .....

Score : .....

Objective: Get familiar with measurements

Tick the correct answer

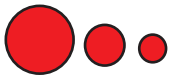

Size

A B C

Which circle is the largest?

A ☑ B ☐ C ☐

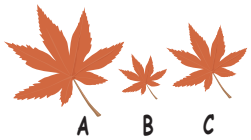

Size

A B C

Which leaf is the largest?

A ☐ B ☐ C ☐

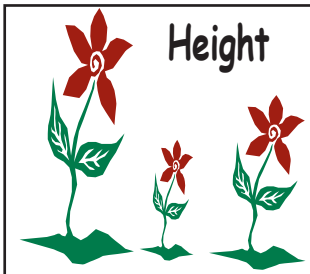

Height

A B C

Which flower is the tallest?

A ☐ B ☐ C ☐

Which flower is the shortest?

A ☐ B ☐ C ☐

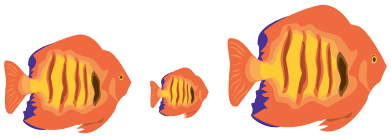

Size

A B C

Which fish is the smallest?

A ☐ B ☐ C ☐

Which fish is the largest?

A ☐ B ☐ C ☐

Weight

House

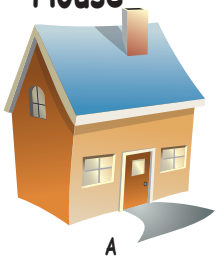

A

Ant

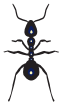

B

Aeroplane

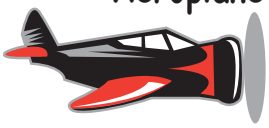

C

Which object is the heaviest?

A ☐ B ☐ C ☐

Which object is the lightest?

A ☐ B ☐ C ☐

Remarks : .....

Total

www.math4children.com

Copy rights: www.math4children.com, Authors . Mphoweh Jude & Futonge Kisito
Email : mphowehnzembayie@gmail.com