Geometry

Name : ..... Class : .....

Score : .....

Which characteristic makes the following sets of figures to fall under the same category?

characteristic

Quadrilaterals

Triangles

Parallelograms

1. 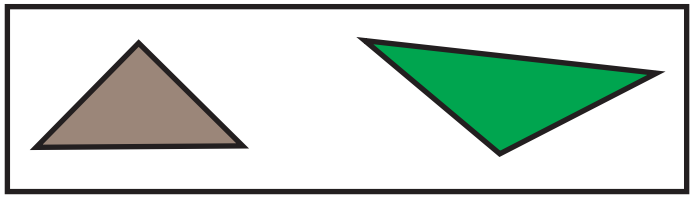

2. 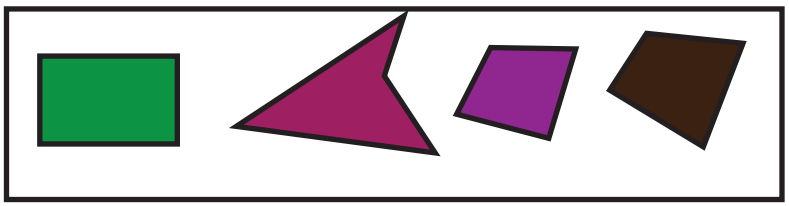

3. 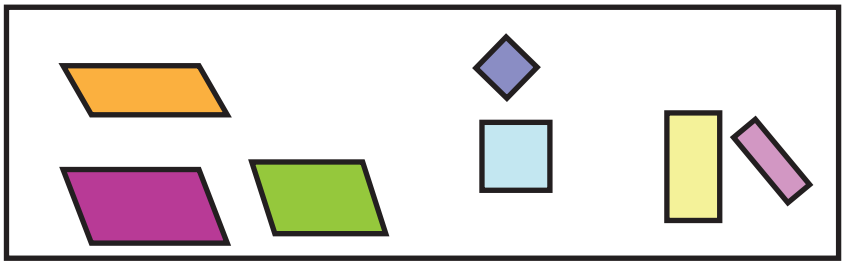

4. 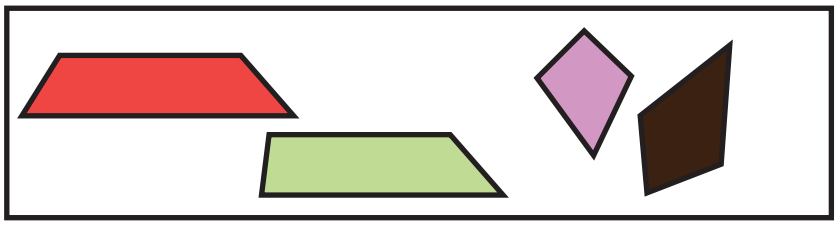

Copy rights: www.math4children.com, Authors . Mphoweh Jude & Futonge Kisito
Email : mphowehnzembayie@gmail.com

Geometry

Name : ..... Class : .....

Score : ..... Answers

Which characteristic makes the following sets of figures to fall under the same category?

characteristic

Quadrilaterals
Triangles
Parallelograms

1.

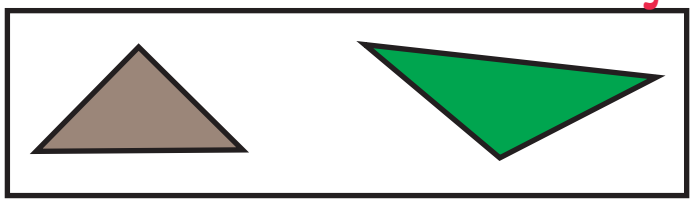

Triangles

2.

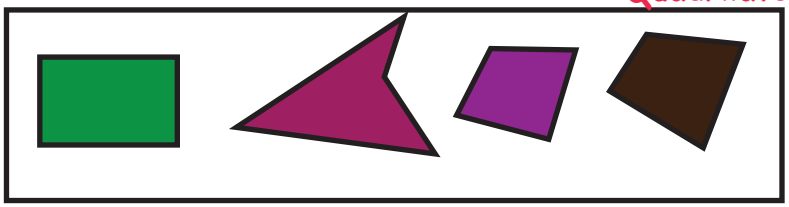

Quadrilaterals

3.

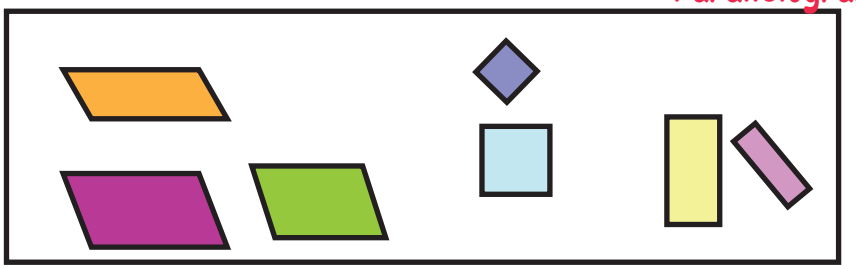

Parallelograms

4.

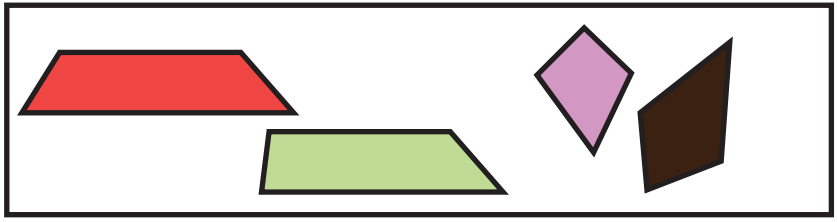

Quadrilaterals

Copy rights: www.math4children.com, Authors . Mphoweh Jude & Futonge Kisito
Email : mphowehnzembayie@gmail.com