Positions

Name : ..... Class : .....

Score : .....

Objective: Understand the position of objects

In what positions are the following ?

tick the correct answer ☑

Woman	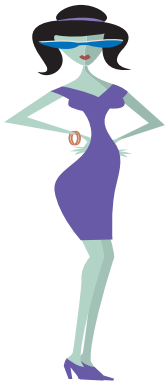	Middle ☐ Bottom ☐ Top ☐
Dog	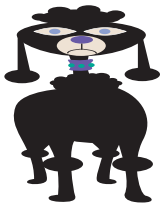	Middle ☐ Bottom ☐ Top ☐
Man	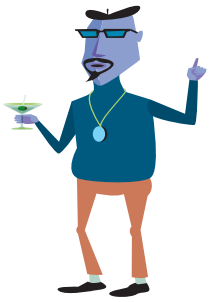	Middle ☐ Bottom ☐ Top ☐

Copy rights: www.math4children.com, Authors . Mphoweh Jude & Futonge Kisito
Email : mphowehnzembayie@gmail.com