Subtraction

Name : ..... Class : .....

Score : .....

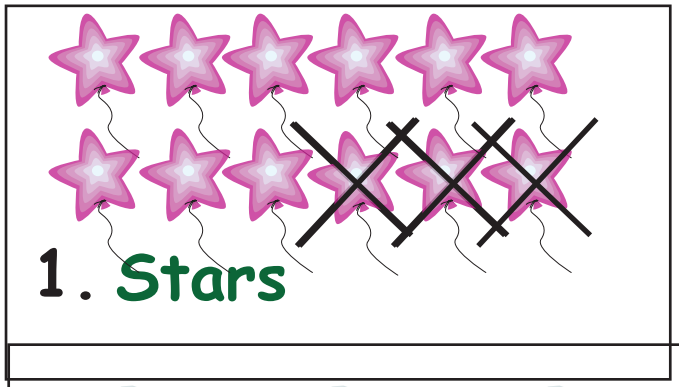

1. Stars

$$\begin{array}{r} 6 \\ -\ 3 \\ \hline \\ \hline \end{array}$$

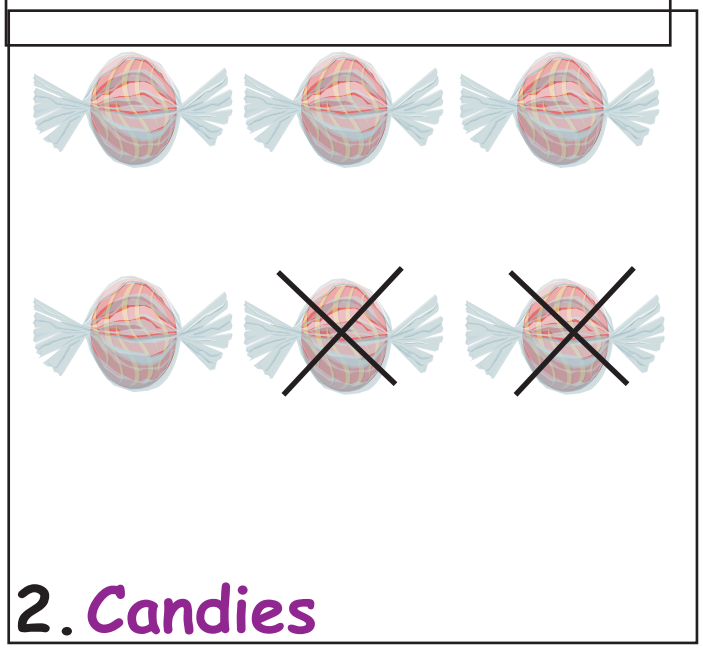

2. Candies

$$\begin{array}{r} 3 \\ -\ 2 \\ \hline \\ \hline \end{array}$$

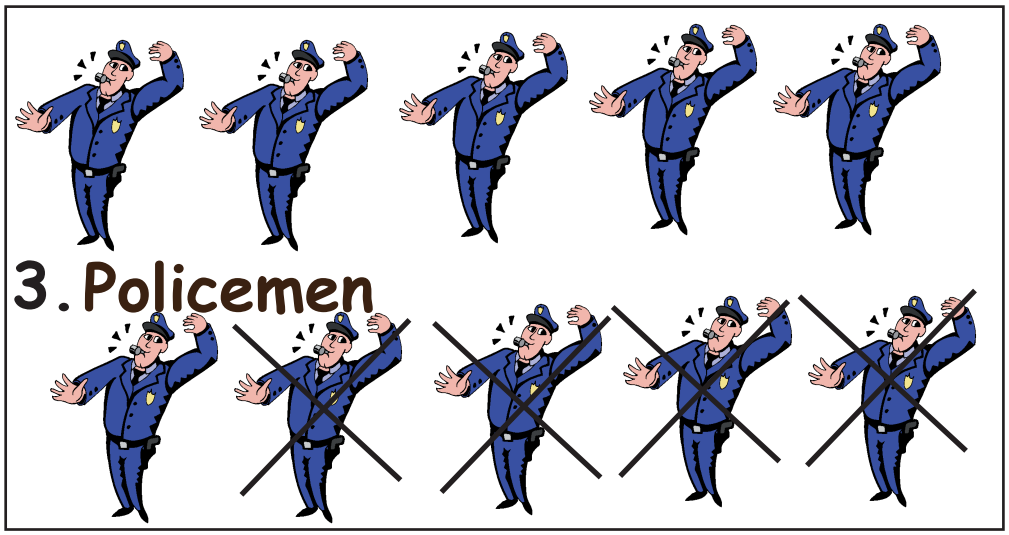

3. Policemen

$$\begin{array}{r} 5 \\ -\ 4 \\ \hline \\ \hline \end{array}$$

Copy rights: www.math4children.com, Authors . Mphoweh Jude & Futonge Kisito

Email : mphowehnzembayie@gmail.com

Subtraction

Name : ..... Class : .....

Score : ..... Answers

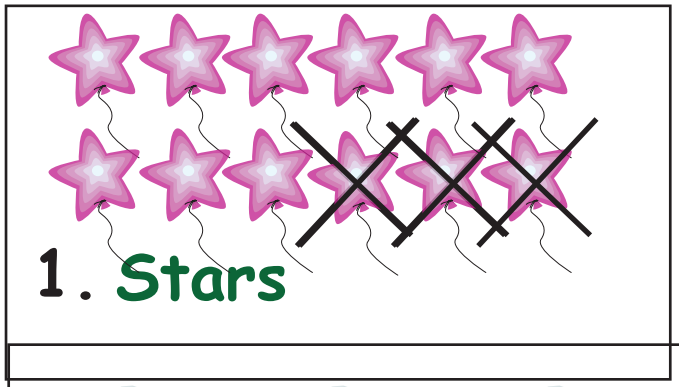

1. Stars

$$\begin{array}{r} 6 \\ -\ 3 \\ \hline 3 \\ \hline \end{array}$$

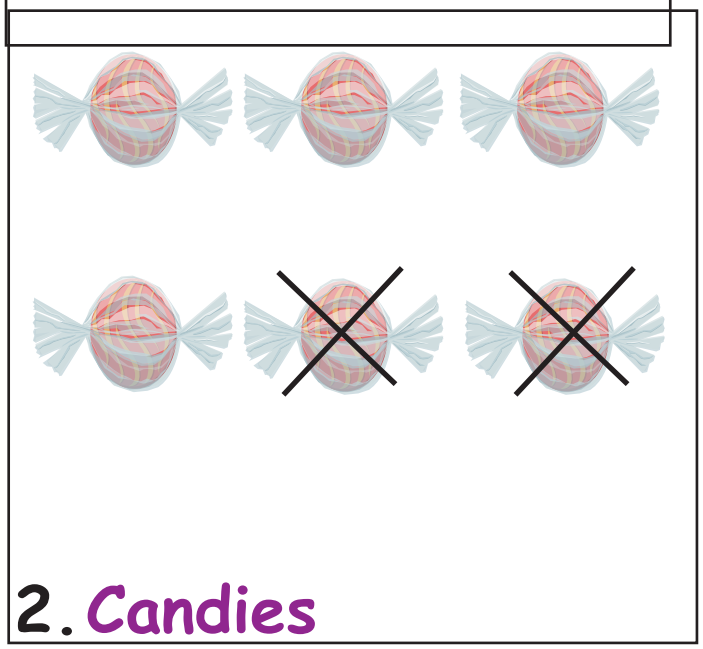

2. Candies

$$\begin{array}{r} 3 \\ -\ 2 \\ \hline 1 \\ \hline \end{array}$$

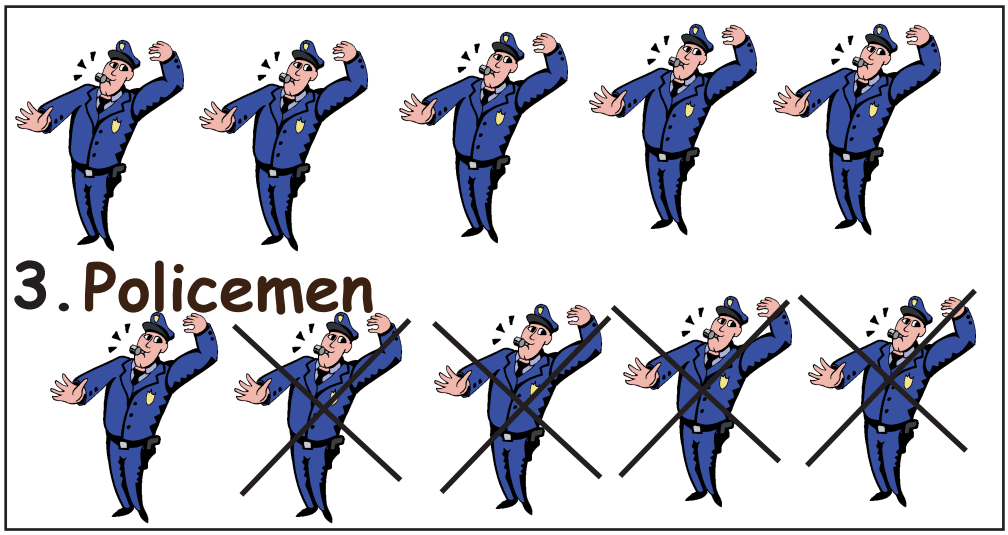

3. Policemen

$$\begin{array}{r} 5 \\ -\ 4 \\ \hline 1 \\ \hline \end{array}$$

www.math4children.com

Copy rights: www.math4children.com, Authors . Mphoweh Jude & Futonge Kisito
Email : mphowehnzembayie@gmail.com