Name: Date:

Time

Show the time for each clock.

1.

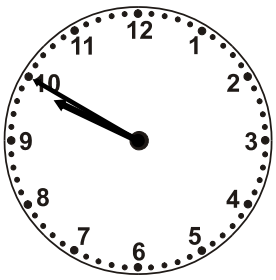

2.

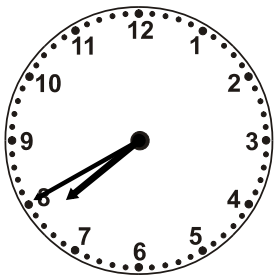

3.

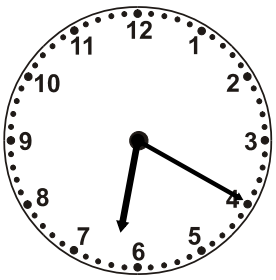

4.

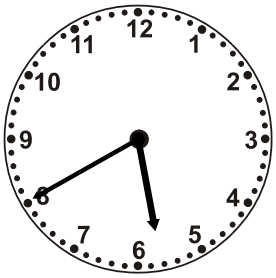

5.

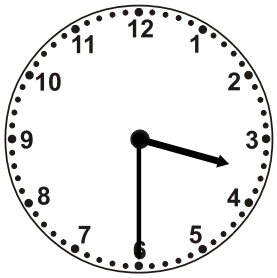

6.

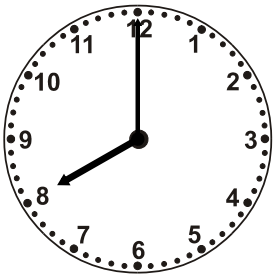

7.

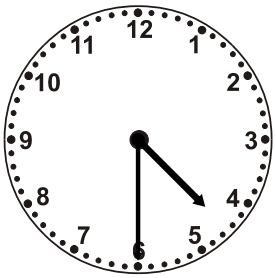

8.

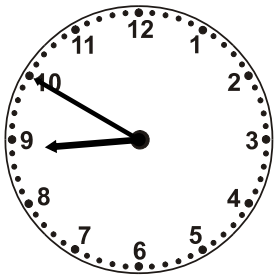

9.

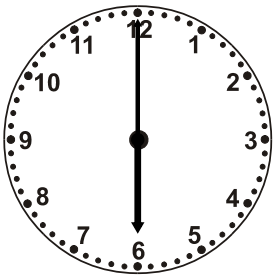

10.

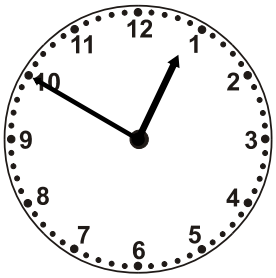

11.

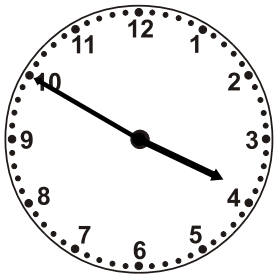

12.

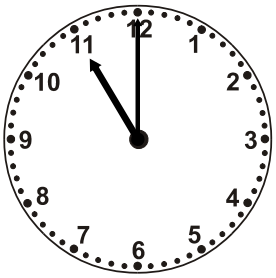

Name: Date:

Time

Show the time for each clock.

1. 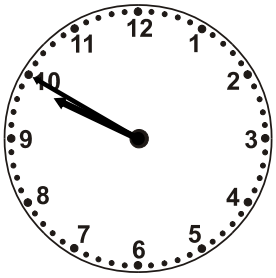

9:50

2. 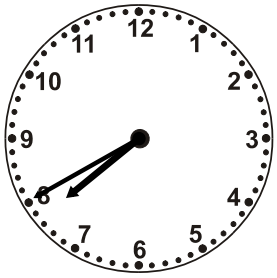

7:40

3. 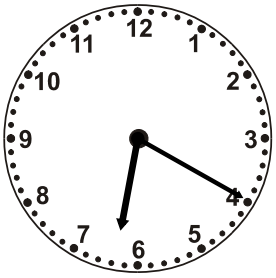

6:20

4. 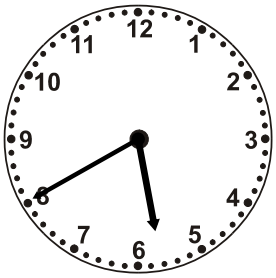

5:40

5. 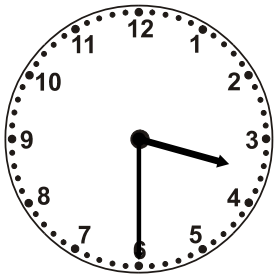

3:30

6. 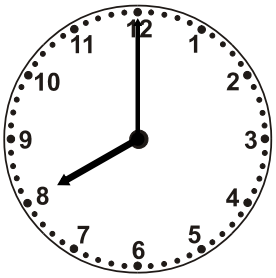

8:00

7. 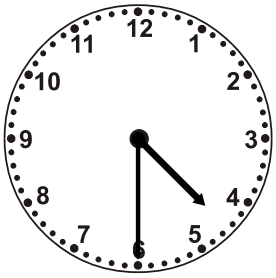

4:30

8. 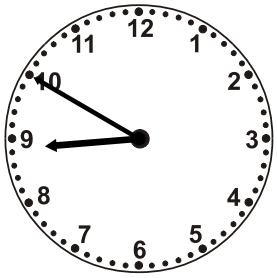

8:50

9. 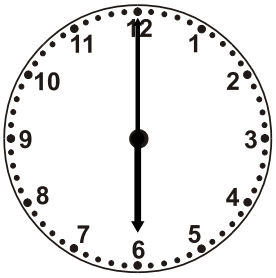

6:00

10. 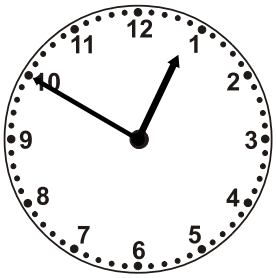

12:50

11. 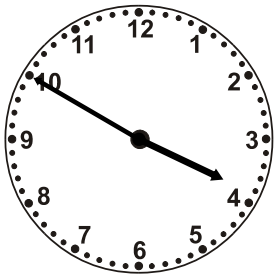

3:50

12. 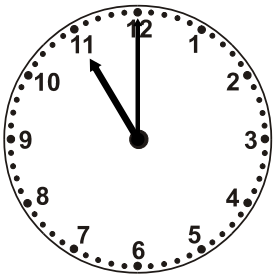

11:00