Name: Date:

Time

Tell the time for each clock.

1.

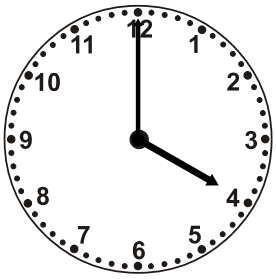

2.

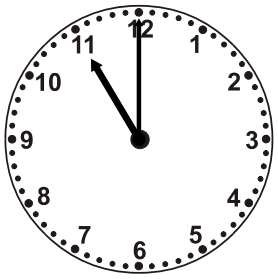

3.

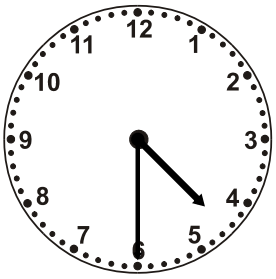

4.

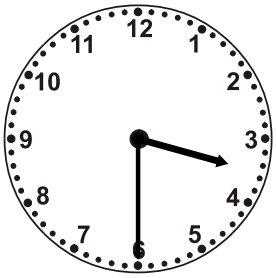

5.

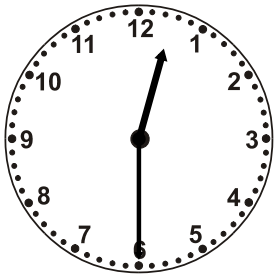

6.

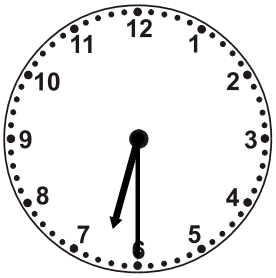

7.

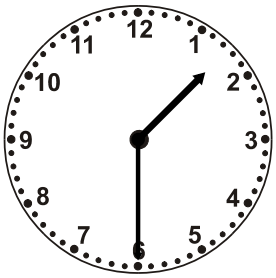

8.

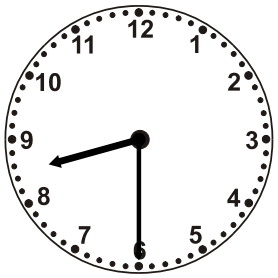

9.

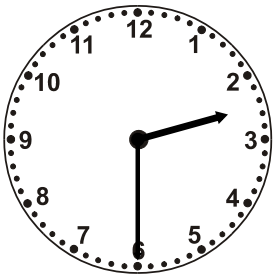

10.

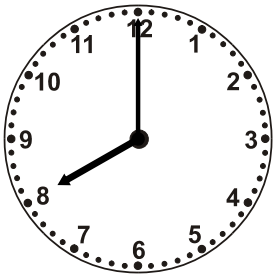

11.

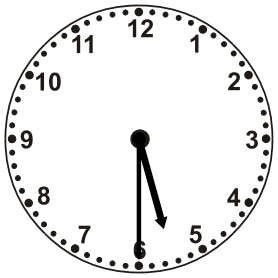

12.

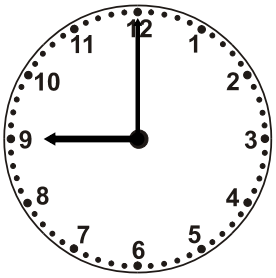

Name: Date:

Time

Tell the time for each clock.

1. 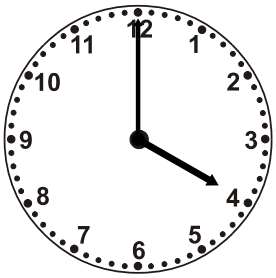

4:00

2. 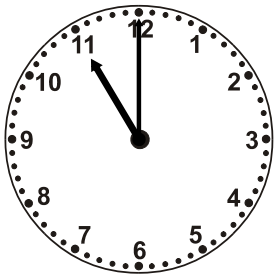

11:00

3. 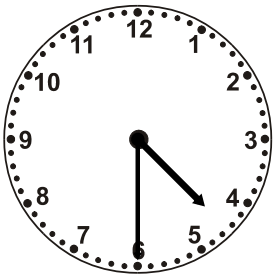

4:30

4. 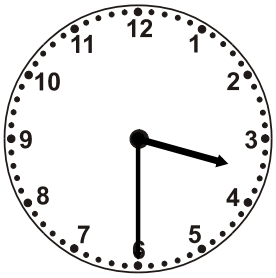

3:30

5. 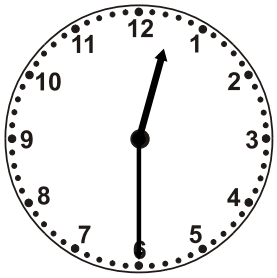

12:30

6. 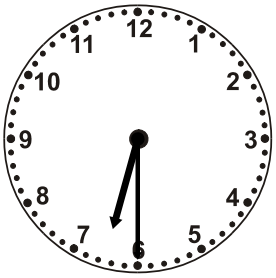

6:30

7. 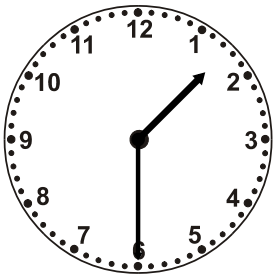

1:30

8. 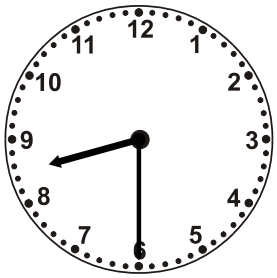

8:30

9. 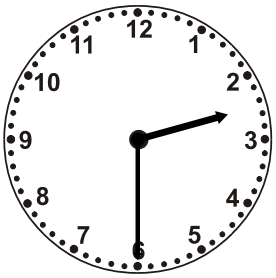

2:30

10. 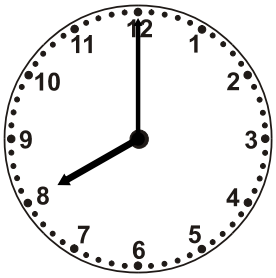

8:00

11. 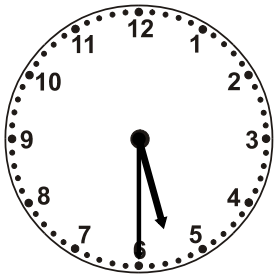

5:30

12. 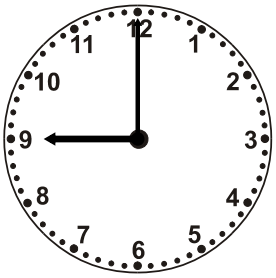

9:00