Name : ..... Class : .....

Probability

Tick the correct answer

1.

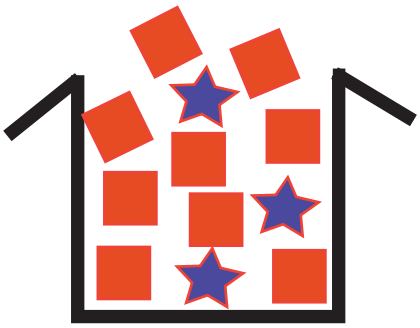

If you pick up an object at random in this box, which object are you most likely to pick up ?

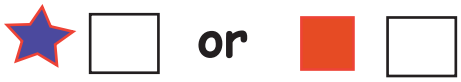

2.

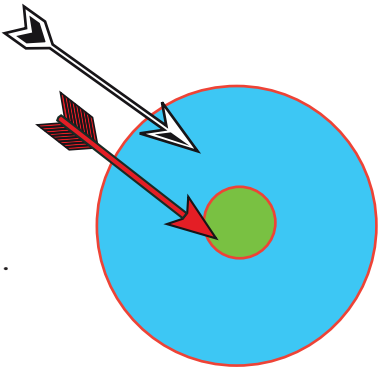

If we shoot an arrow at this board; which area is it most likely to hit ?

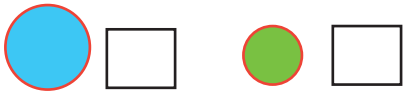

3.

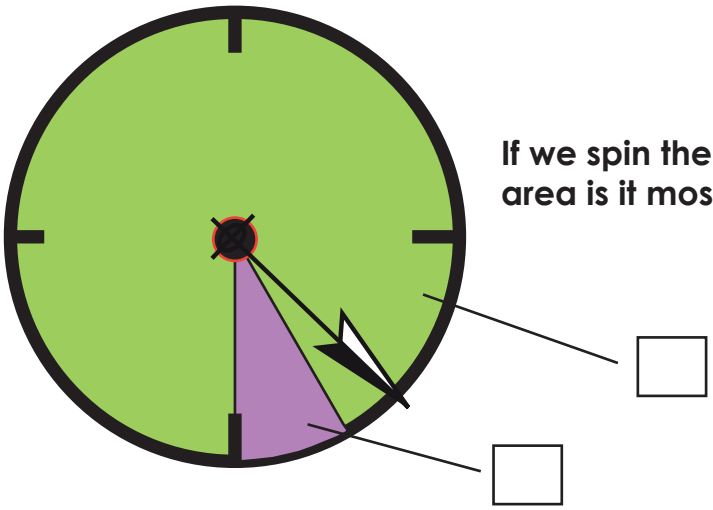

If we spin the arrow round the wheel; which area is it most likely to point to?

Answers

1.

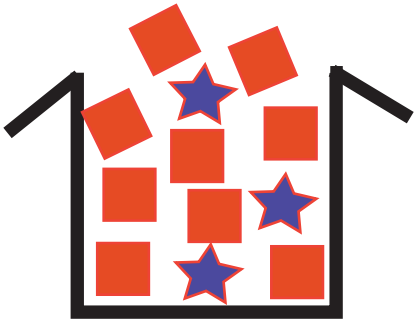

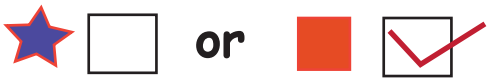

2.

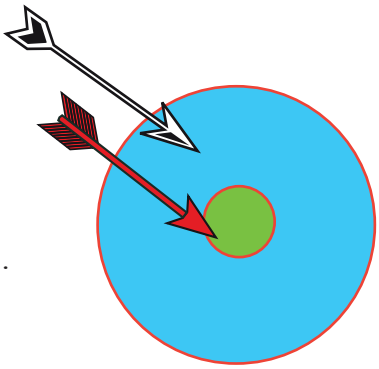

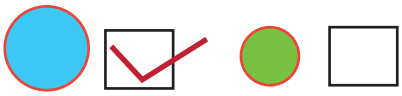

3.

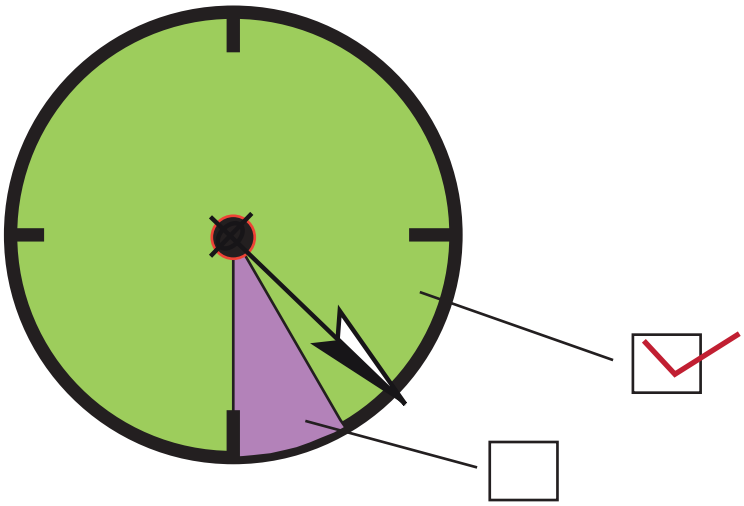