Name: _____ Date: _____

Fractions

Write the fraction of the set that is shaded:

1)

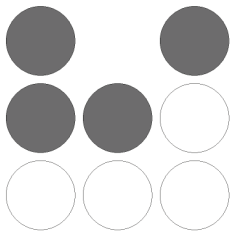

_____

2)

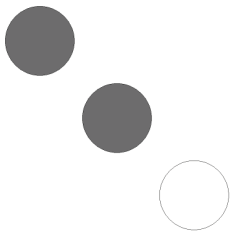

_____

3)

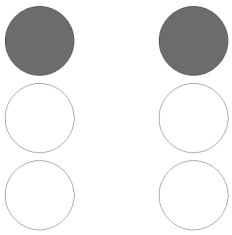

_____

4)

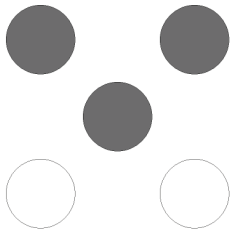

_____

5)

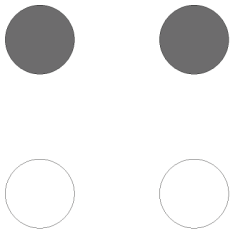

_____

6)

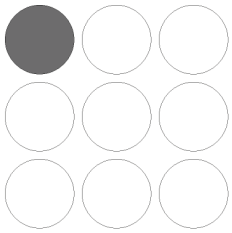

_____

7)

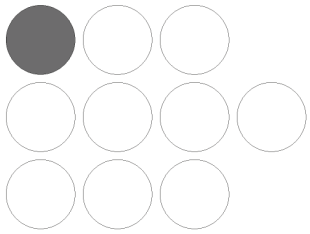

_____

8)

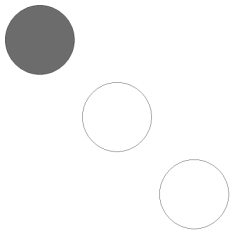

_____

9)

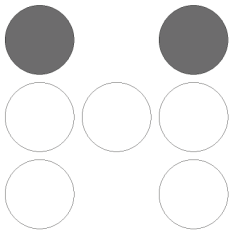

_____

Name: _____ Date: _____

Fractions

Write the fraction of the set that is shaded:

1)

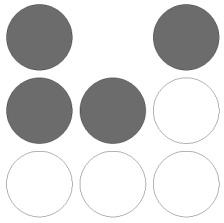

4/8

2)

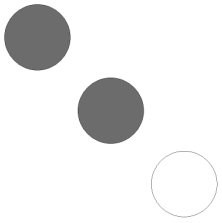

2/3

3)

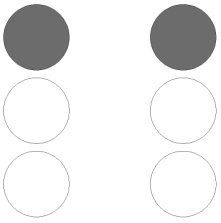

2/6

4)

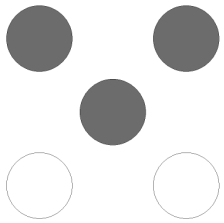

3/5

5)

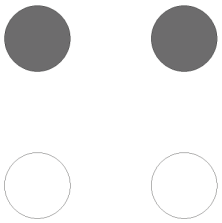

2/4

6)

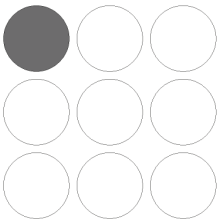

1/9

7)

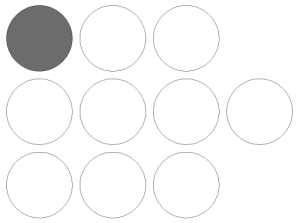

1/10

8)

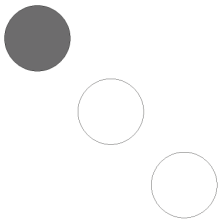

1/3

9)

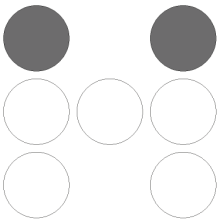

2/7