Name : ..... Class : .....

Shapes

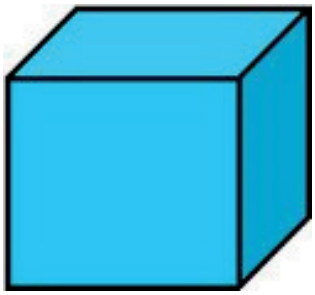

What shapes are these ?

1. _____

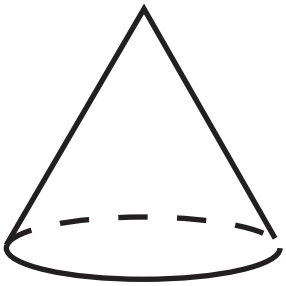

2. _____

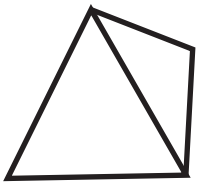

3. _____

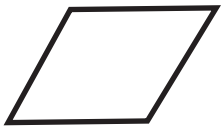

4. _____

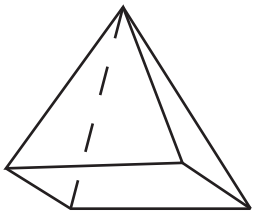

5. _____

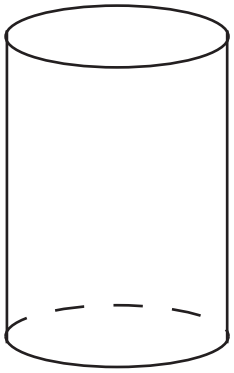

6. _____

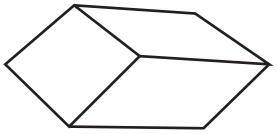

7. _____

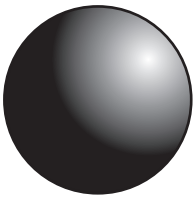

8. _____

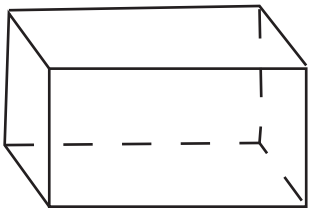

9. _____

Answers

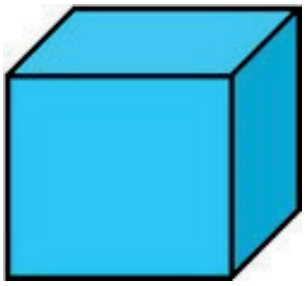

1. Cube

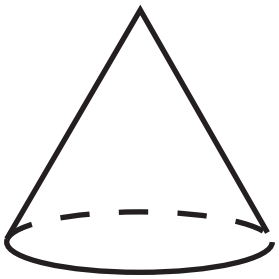

2. Cone

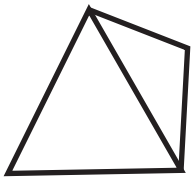

3. Pyramid

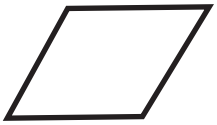

4. Parallelogram

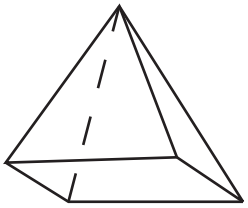

5. Pyramid

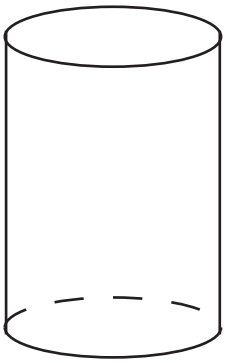

6. Cylinder

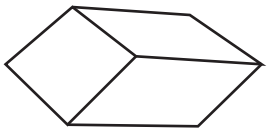

7. Prism

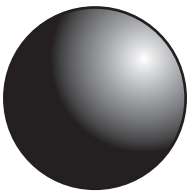

8. Sphere

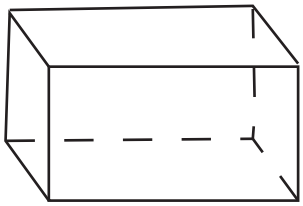

9. Cuboid