Name : ..... Class : .....

Measurements

Length and height

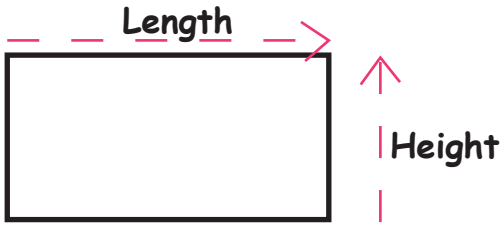

Measure the indicated sections using a ruler and fill in the answer in the space provided

Length

Height

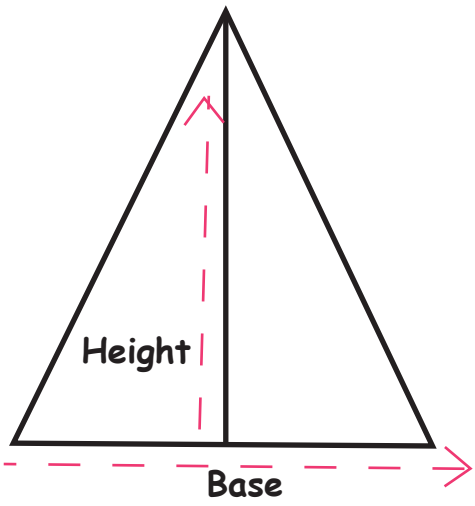

Height

Base

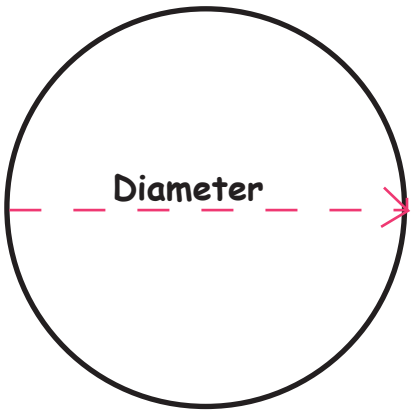

Diameter

Answers

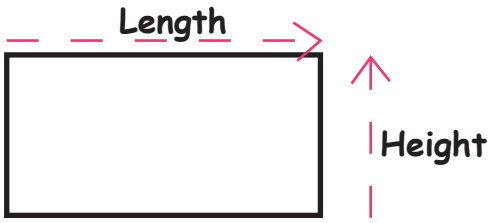

Measure the indicated sections using a ruler and fill in the answer in the space provided

Length

Height

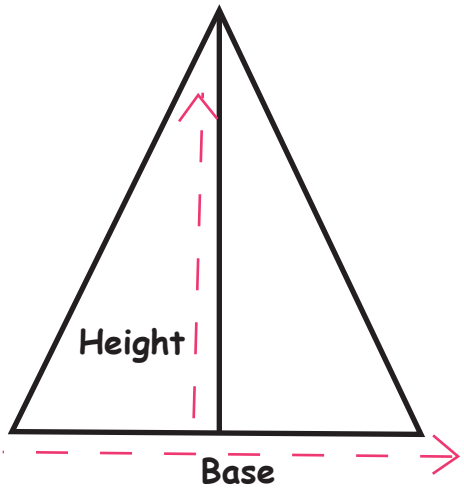

Height

Base

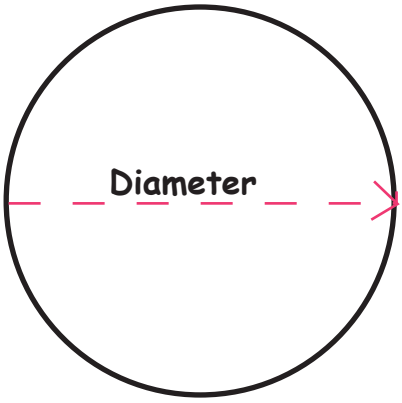

Diameter

N.B:The answers of this exercise all depend on the size after printing.