Name : ..... Class : .....

Fractions

Which expression suits the following divisions ?

Tick the correct answer ☑

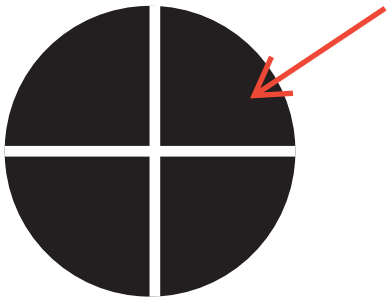	1/2 = half ☐ 1/3 = one third ☐ 1/4 = one quarter ☐
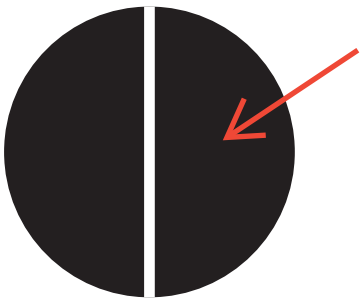	1/2 = half ☐ 1/3 = one third ☐ 1/4 = one quarter ☐
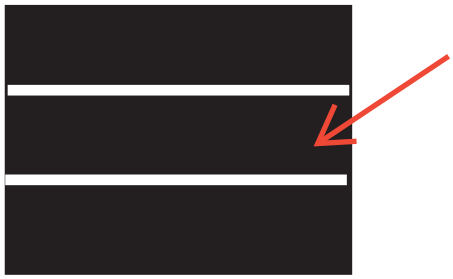	1/2 = half ☐ 1/3 = one third ☐ 1/4 = one quarter ☐