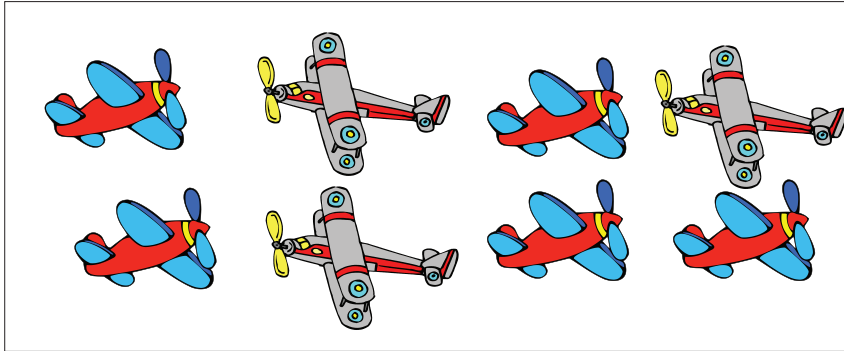


Name : Class :

Fractions


What fractions do the following objects represent ?

1)







2)







Answers

1)  $\frac{5}{8}$

 $\frac{3}{8}$

2)  $\frac{2}{4}$

 $\frac{2}{4}$