Name: _____ Date: _____

Congruent shapes

1)

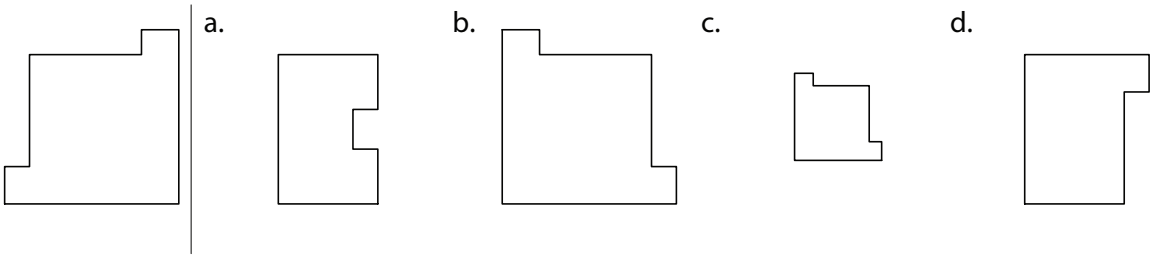

Select the shape that is CONGRUENT to the shape on the left:

2)

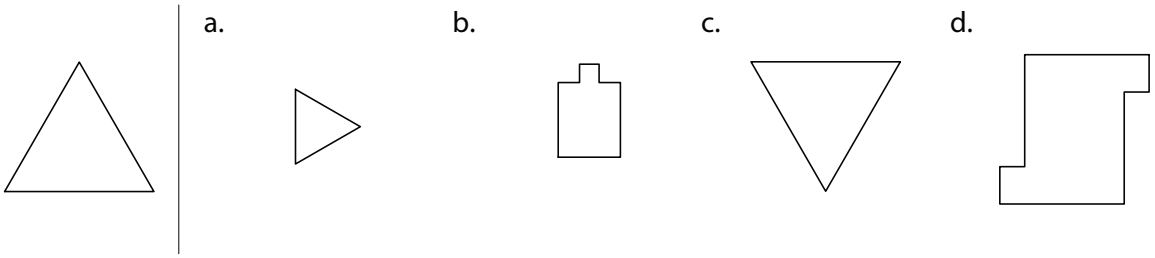

Select the shape that is CONGRUENT to the shape on the left:

3)

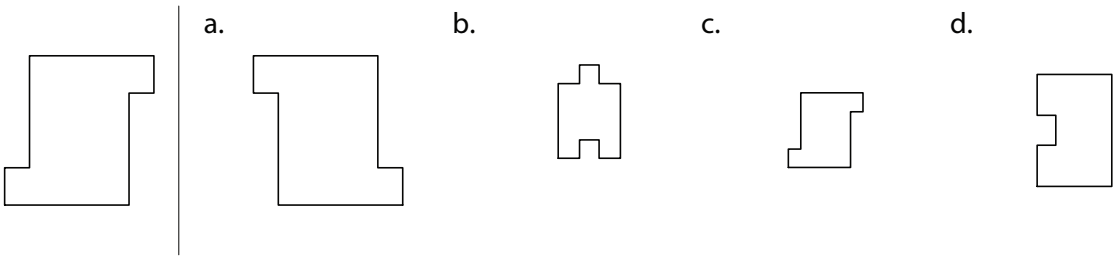

Select the shape that is CONGRUENT to the shape on the left:

4)

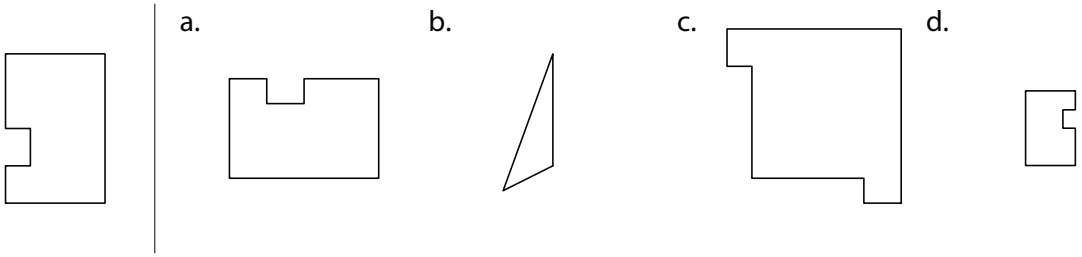

Select the shape that is CONGRUENT to the shape on the left:

Name: _____ Date: _____

Congruent shapes

1)

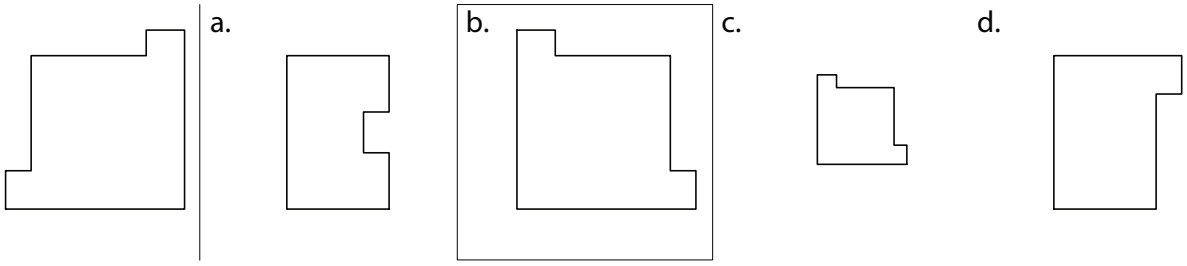

Select the shape that is CONGRUENT to the shape on the left:

2)

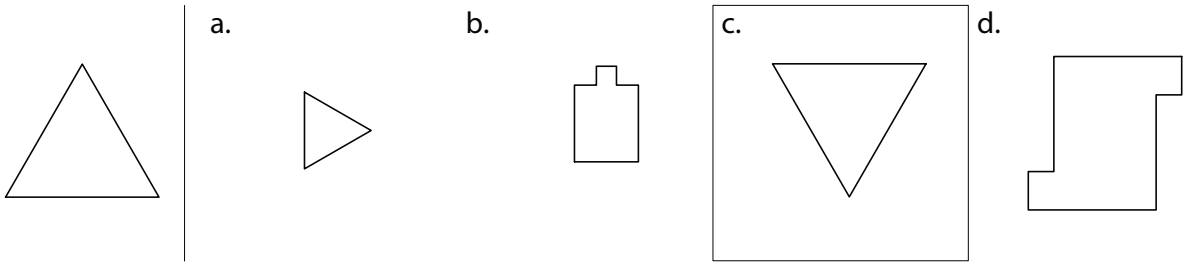

Select the shape that is CONGRUENT to the shape on the left:

3)

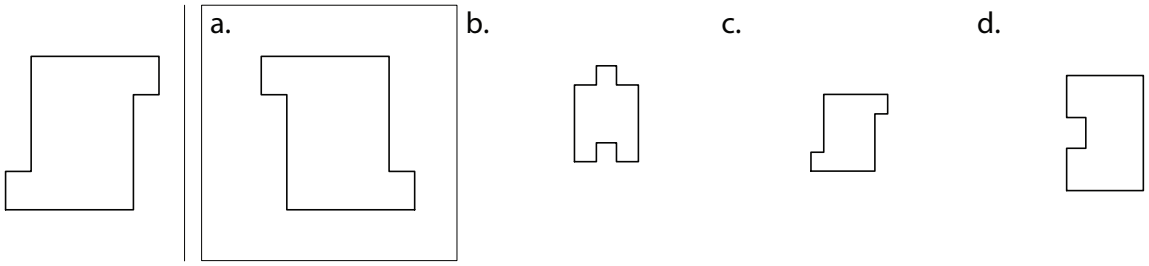

Select the shape that is CONGRUENT to the shape on the left:

4)

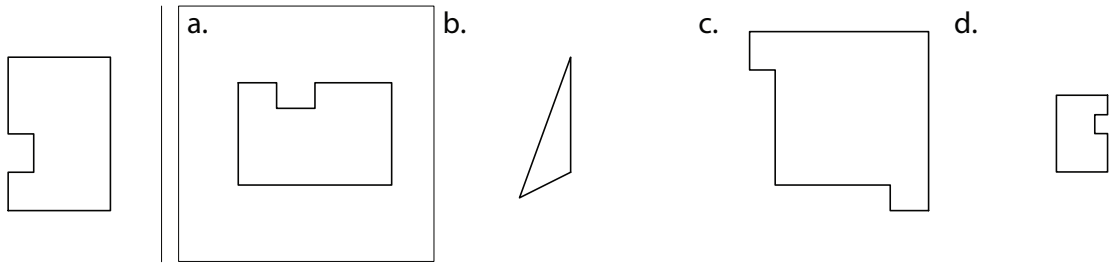

Select the shape that is CONGRUENT to the shape on the left:

Math4childrenplus.com