Name : ..... Class : .....

Patterns

Growing patterns

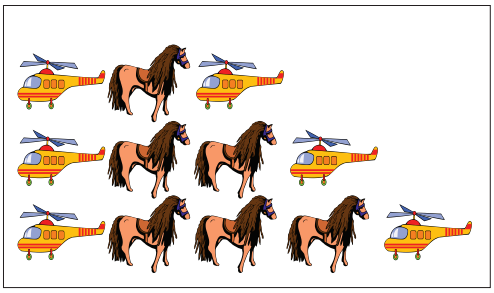

1)

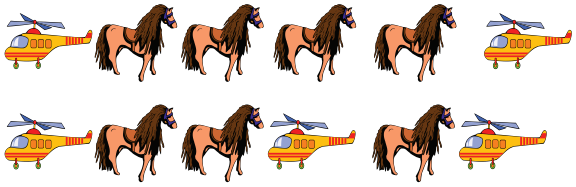

Which pattern comes next ?

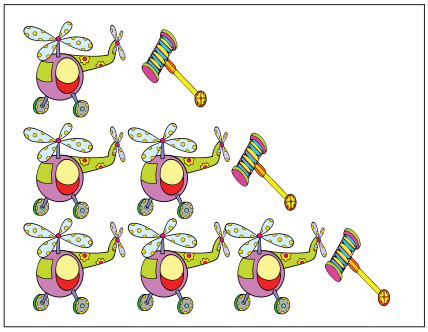

2)

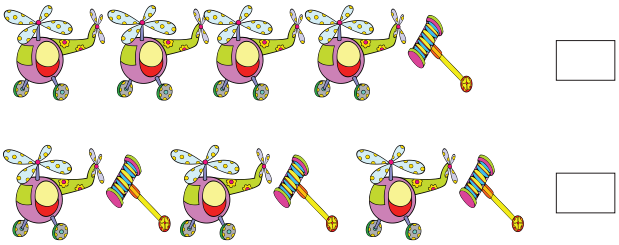

Which pattern comes next ?

Answers

Growing patterns

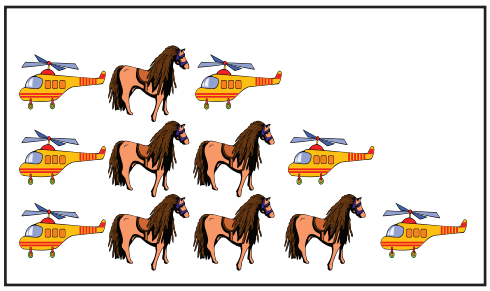

1)

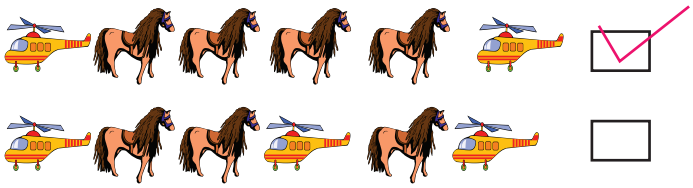

Which pattern follows the one above ?

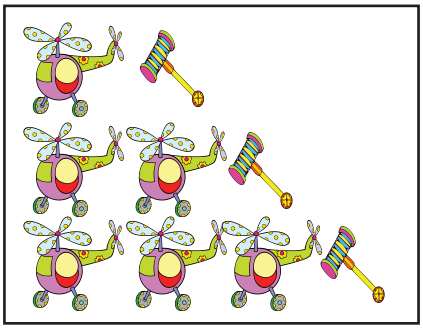

2)

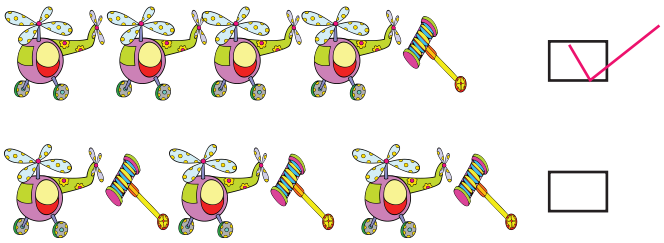

Which pattern follows the one above ?