Name: Class:

Time

Show the time for each clock.

1. 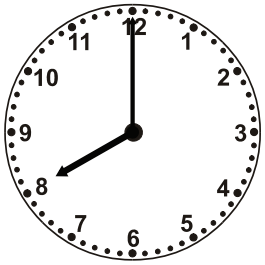

2. 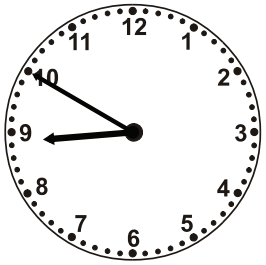

3. 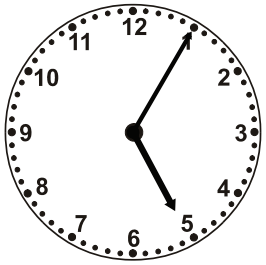

4. 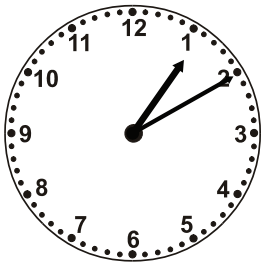

5. 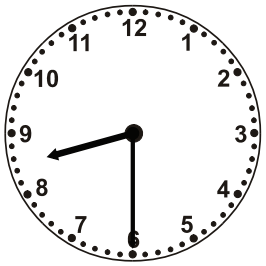

6. 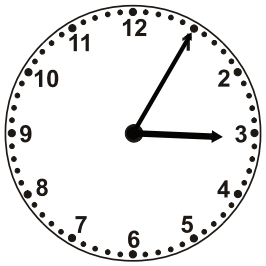

7. 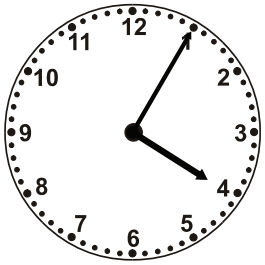

8. 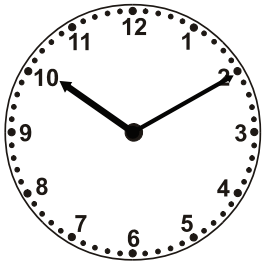

9. 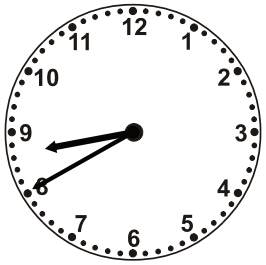

10. 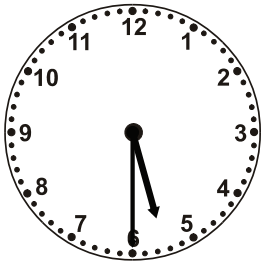

11. 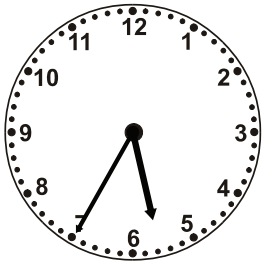

12. 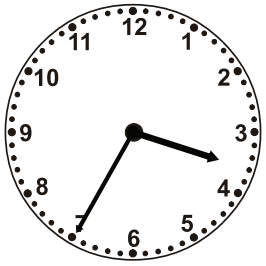

Name: Class:

Time

Show the time for each clock.

1. 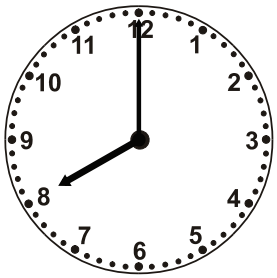

8:00

2. 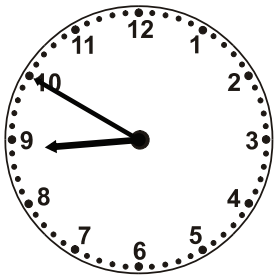

8:50

3. 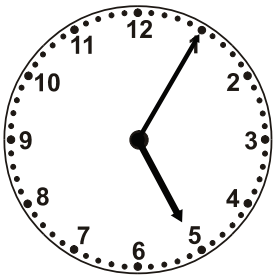

5:05

4. 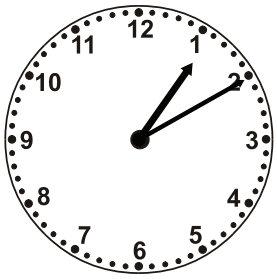

1:10

5. 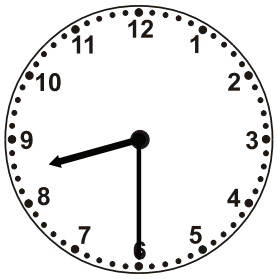

8:30

6. 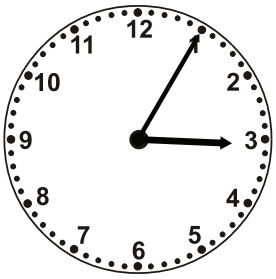

3:05

7. 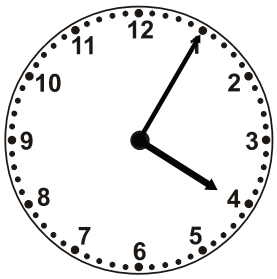

4:05

8. 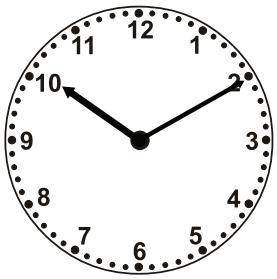

10:10

9. 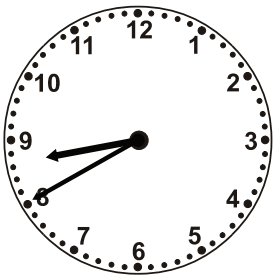

8:40

10. 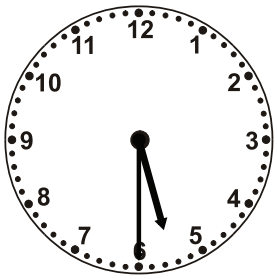

5:30

11. 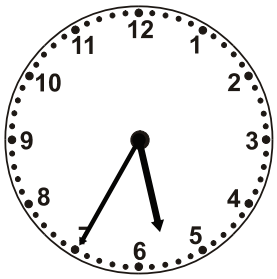

5:35

12. 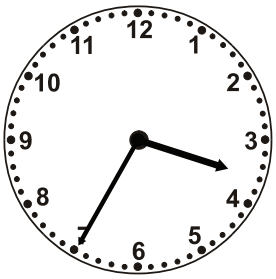

3:35

Math4childrenplus.com