Name : ..... Class : .....

Fractions

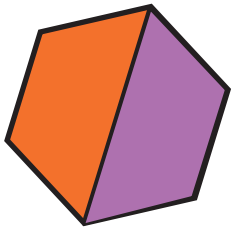

Which fraction do the shaded areas represent ?

1.

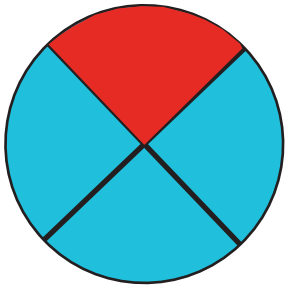

2.

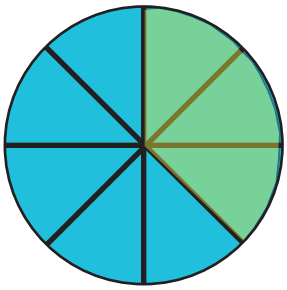

3.

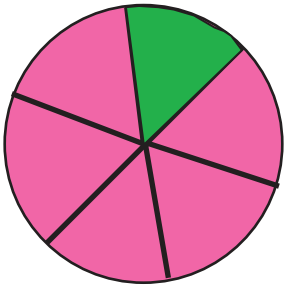

4.

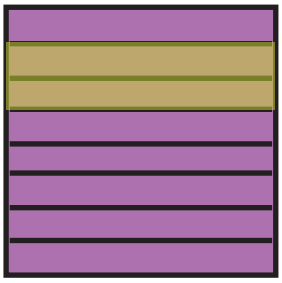

5.

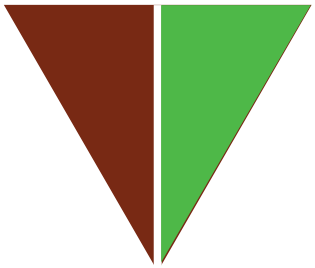

6.

Answers

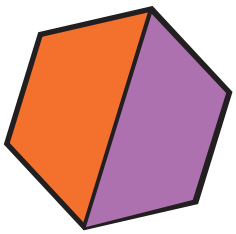

Which fraction do the shaded areas represent ?

1. 1/2

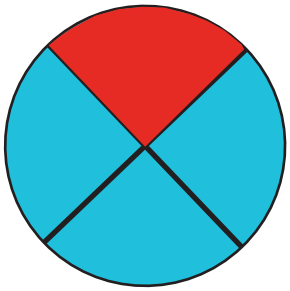

2. 1/4

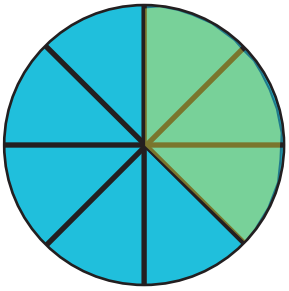

3. 3/8

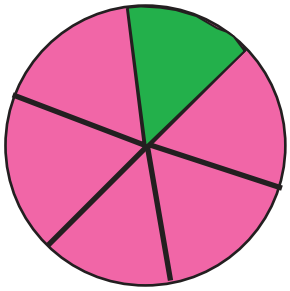

4. 1/6

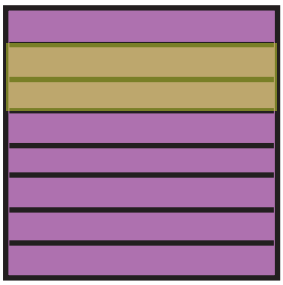

5. 2/8

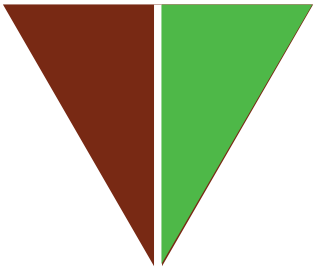

6. 1/2