PLACE VALUE

Write the value of the numbers illustrated below

N.B. Each column is a bar of ten blocks apart from question 5.

1. 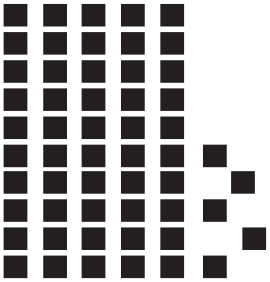

_____

2. 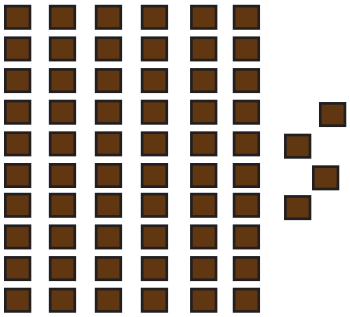

_____

3. 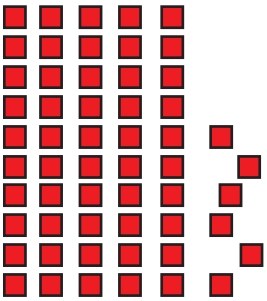

_____

4. 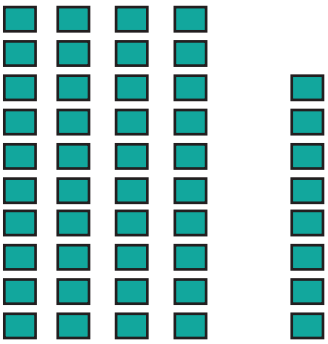

_____

5. 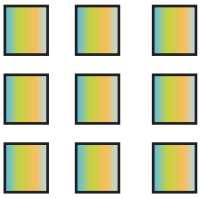

_____

6. 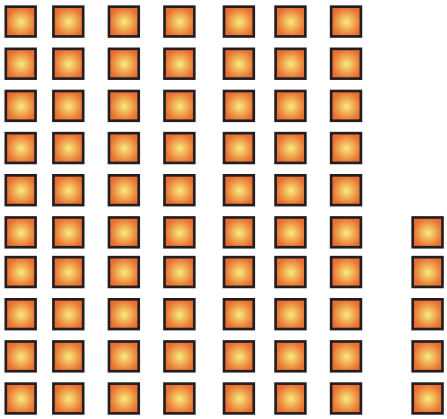

_____

7. 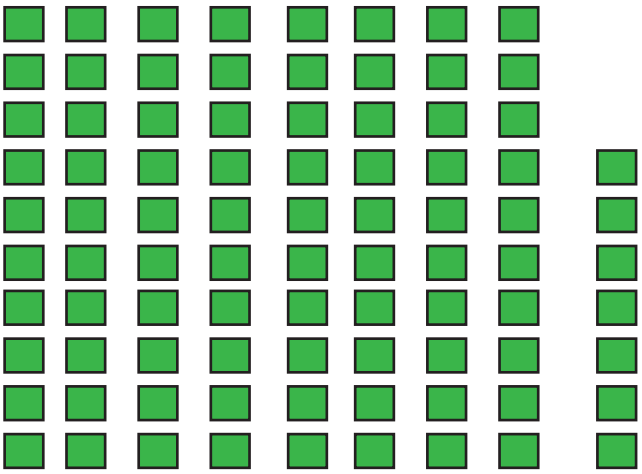

_____