Name: Class:

Time

Show the time for each clock.

1. 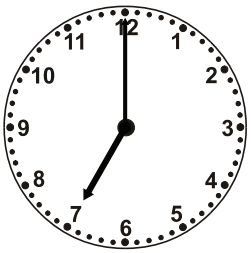

2. 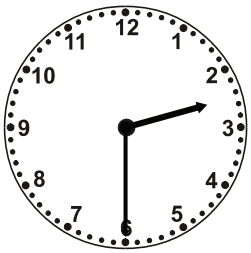

3. 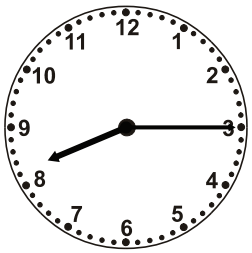

4. 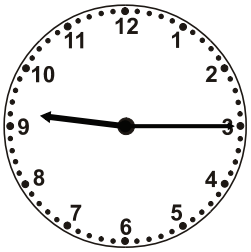

5. 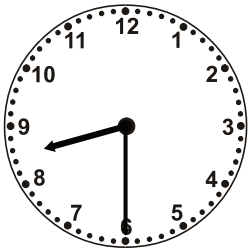

6. 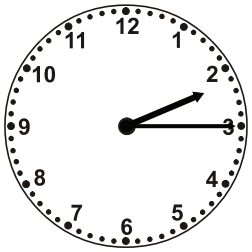

7. 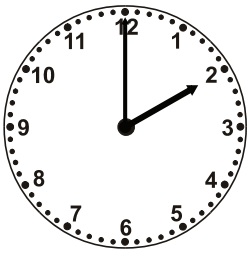

8. 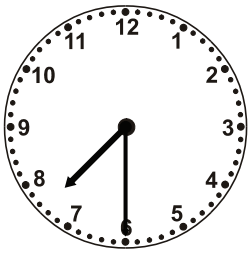

9. 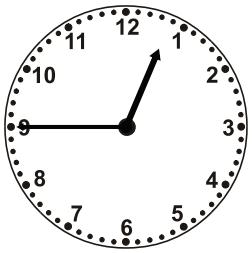

10. 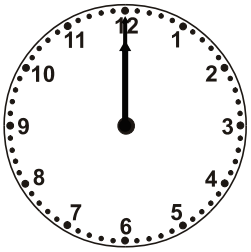

11. 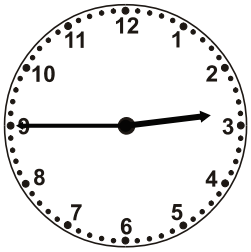

12. 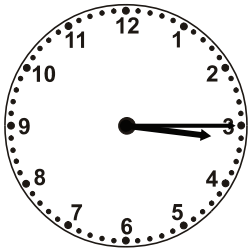

Name: Class:

Time

Show the time for each clock.

1. 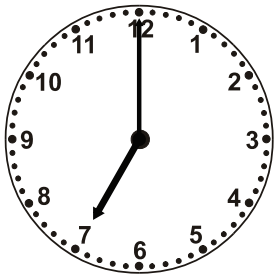

7:00

2. 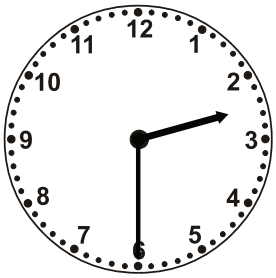

2:30

3. 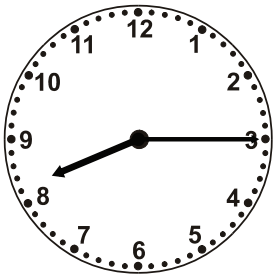

8:15

4. 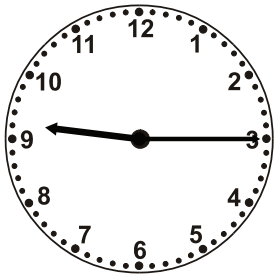

9:15

5. 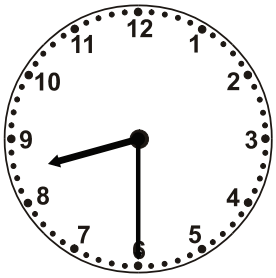

8:30

6. 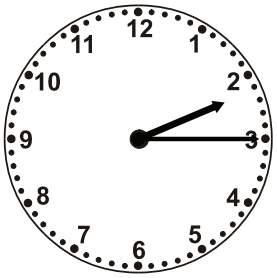

2:15

7. 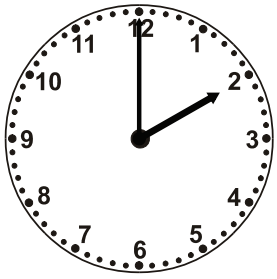

2:00

8. 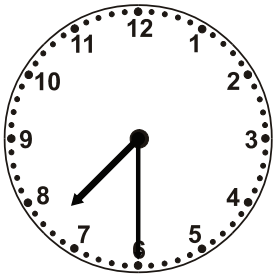

7:30

9. 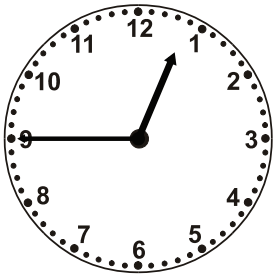

12:45

10. 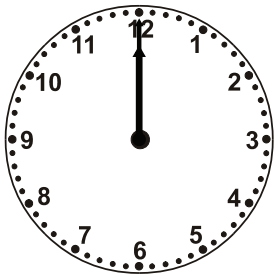

12:00

11. 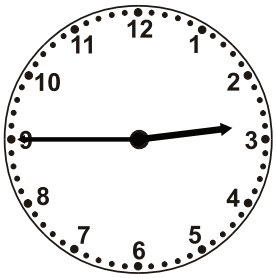

2:45

12. 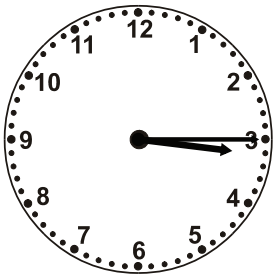

3:15

Math4childrenplus.com