Name: Class:

Money - US dollars.

Add the coins.

1. 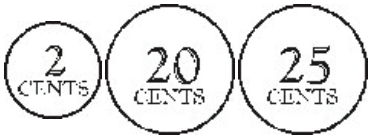

= _____

2. 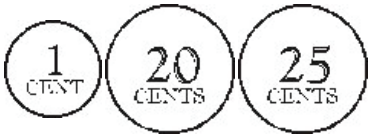

= _____

3. 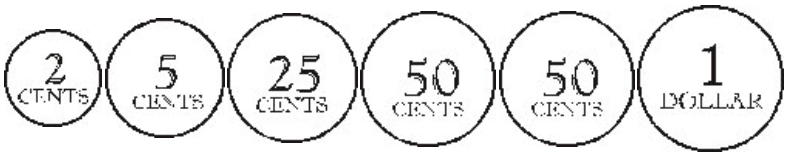

= _____

4. 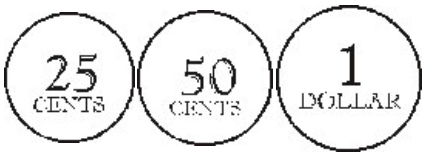

= _____

5. 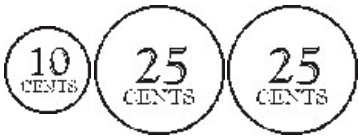

= _____

6. 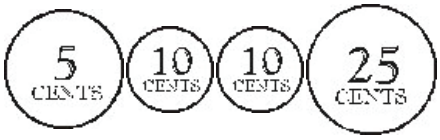

= _____

7. 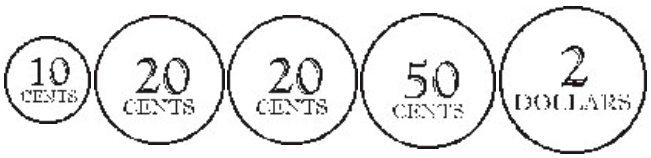

= _____

Name: Class:

Money - US dollars.

Add the coins.

1. 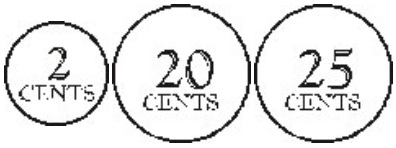

= 47¢

2. 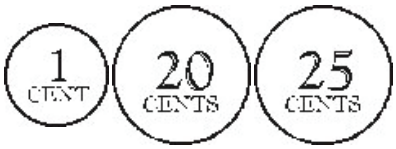

= 46¢

3. 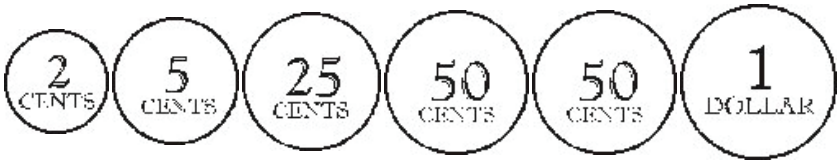

= 232¢

4. 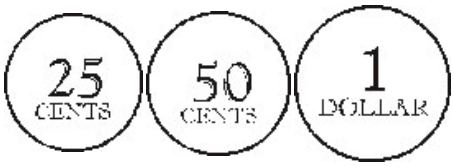

= 175¢

5. 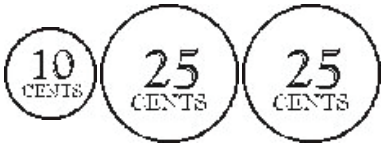

= 60¢

6. 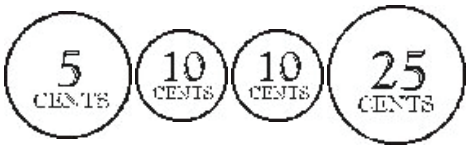

= 50¢

7. 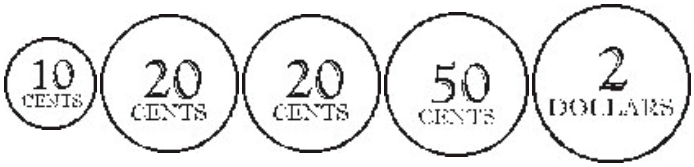

= 300¢