Name: _____ Date: _____

Write the fraction of the set that is shaded:

1)

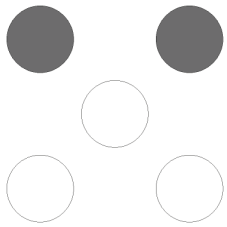

_____

2)

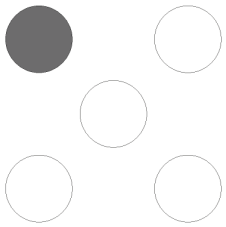

_____

3)

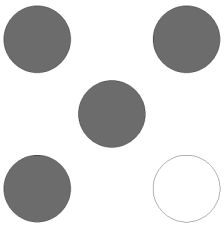

_____

4)

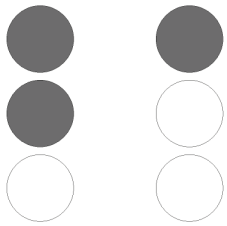

_____

5)

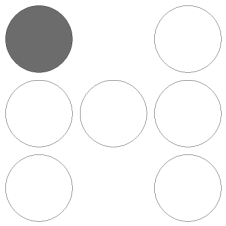

_____

6)

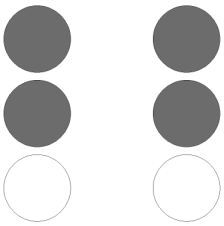

_____

7)

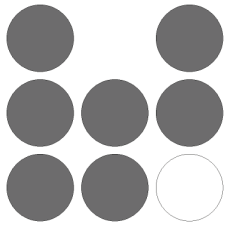

_____

8)

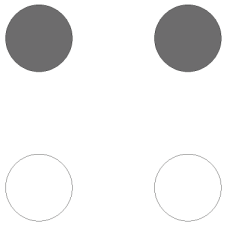

_____

9)

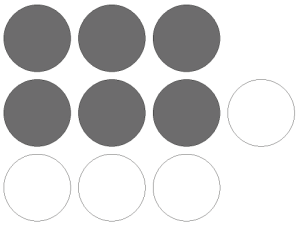

_____